Addition

Exercises

NAME

Making 10【1】

DATE

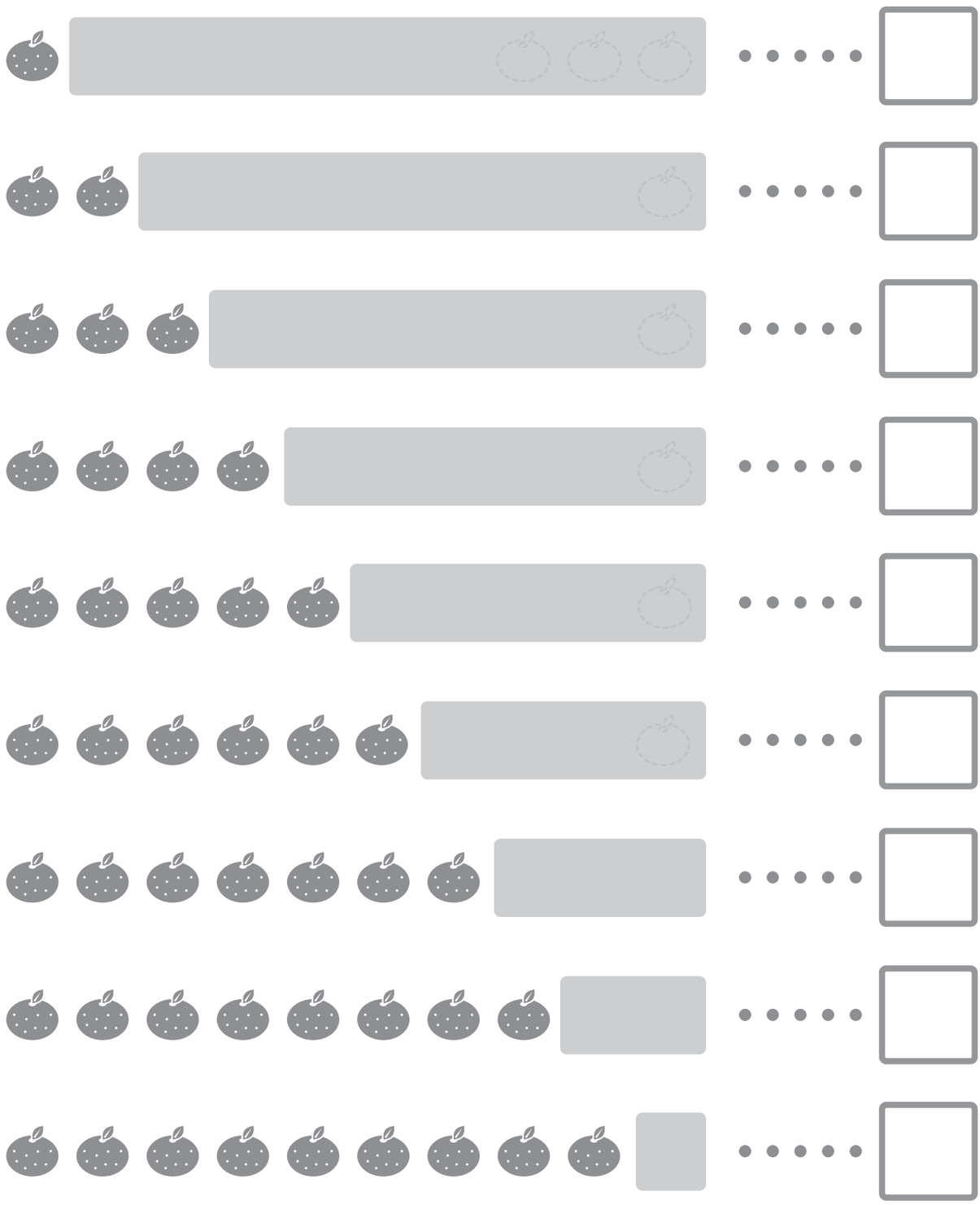

Fill in the missing number to make these add up to 10.

Note

Score

STUDY WITH
en.studywith.net

Addition

Solution

Making 10【1】

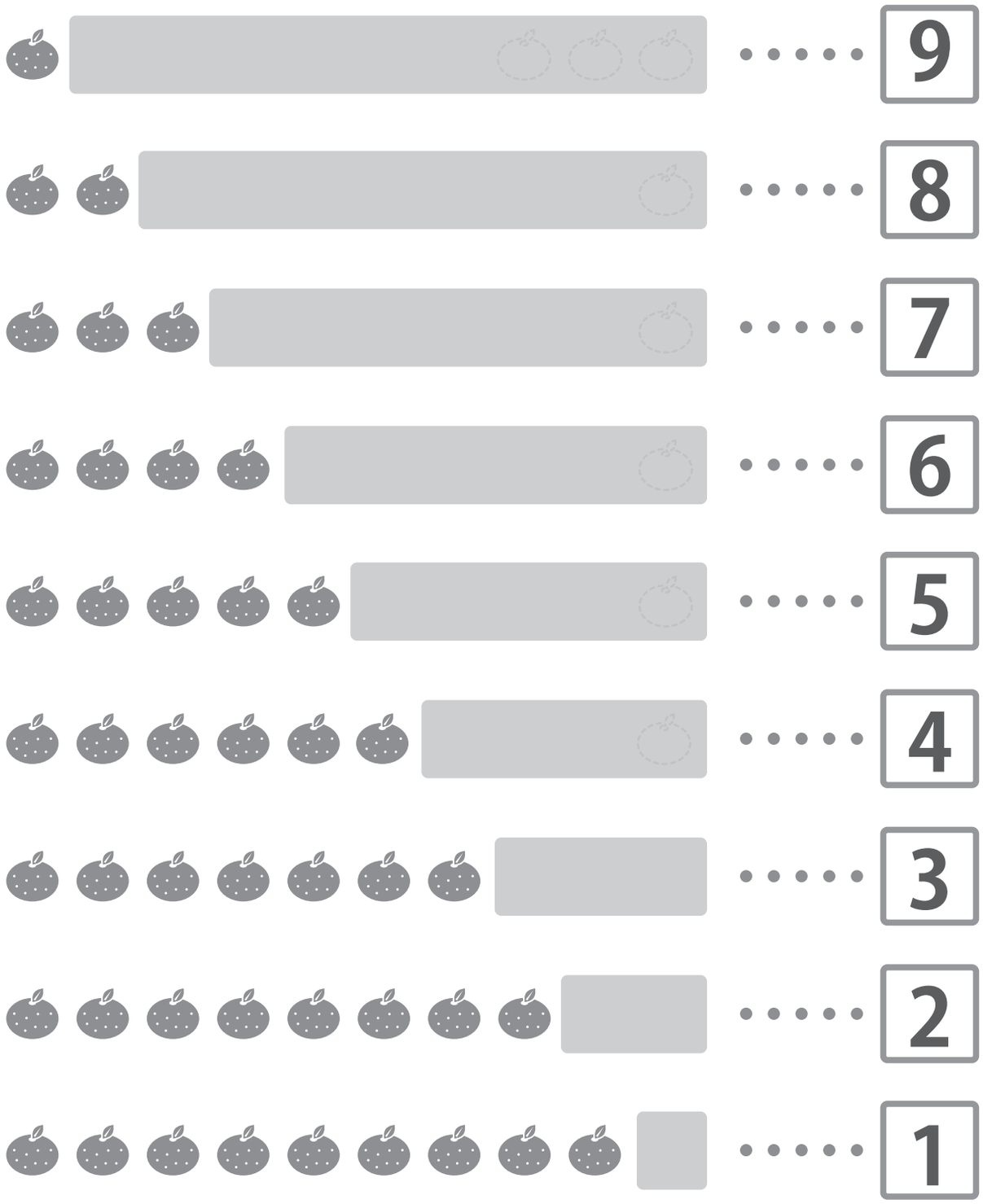

STUDY WITH
en.studywith.net